Name : _____ Section : _____ Page

Treble Clef and Staff Homework

1

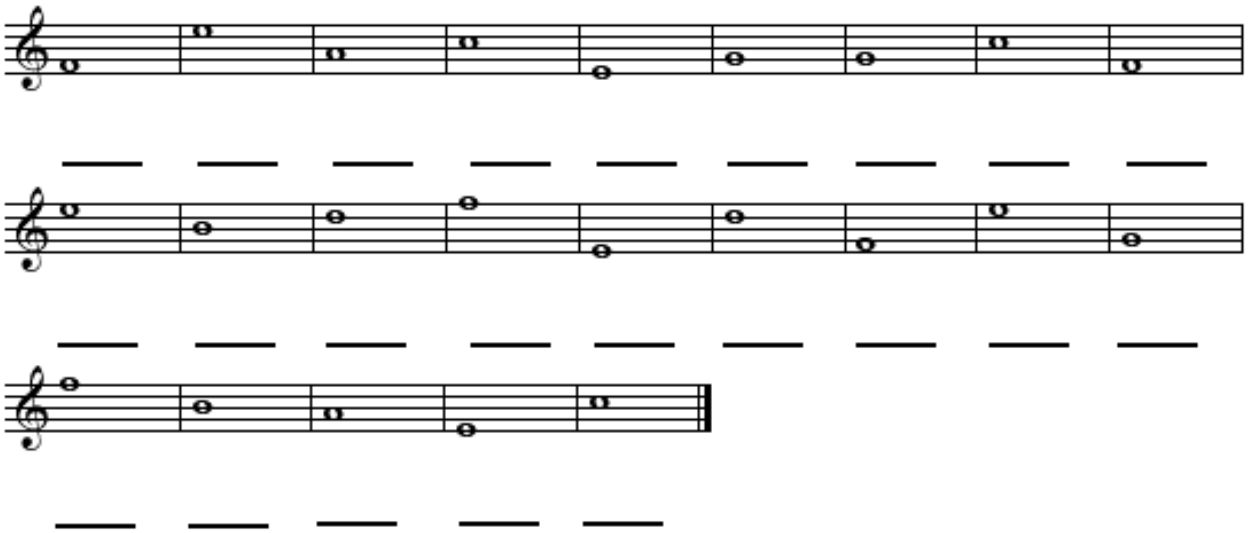

Write the letter names of the following notes. USE CAPITAL LETTERS.

2

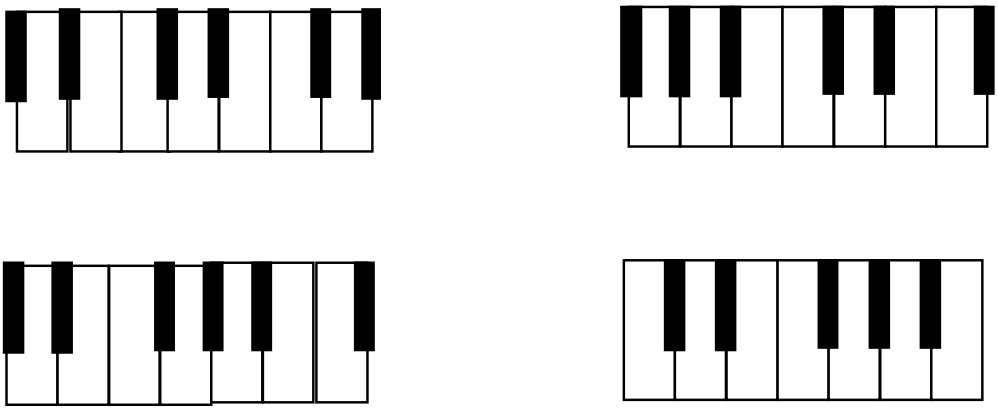

Place an asterisk (*) on the keyboard where the note C would be located.

3

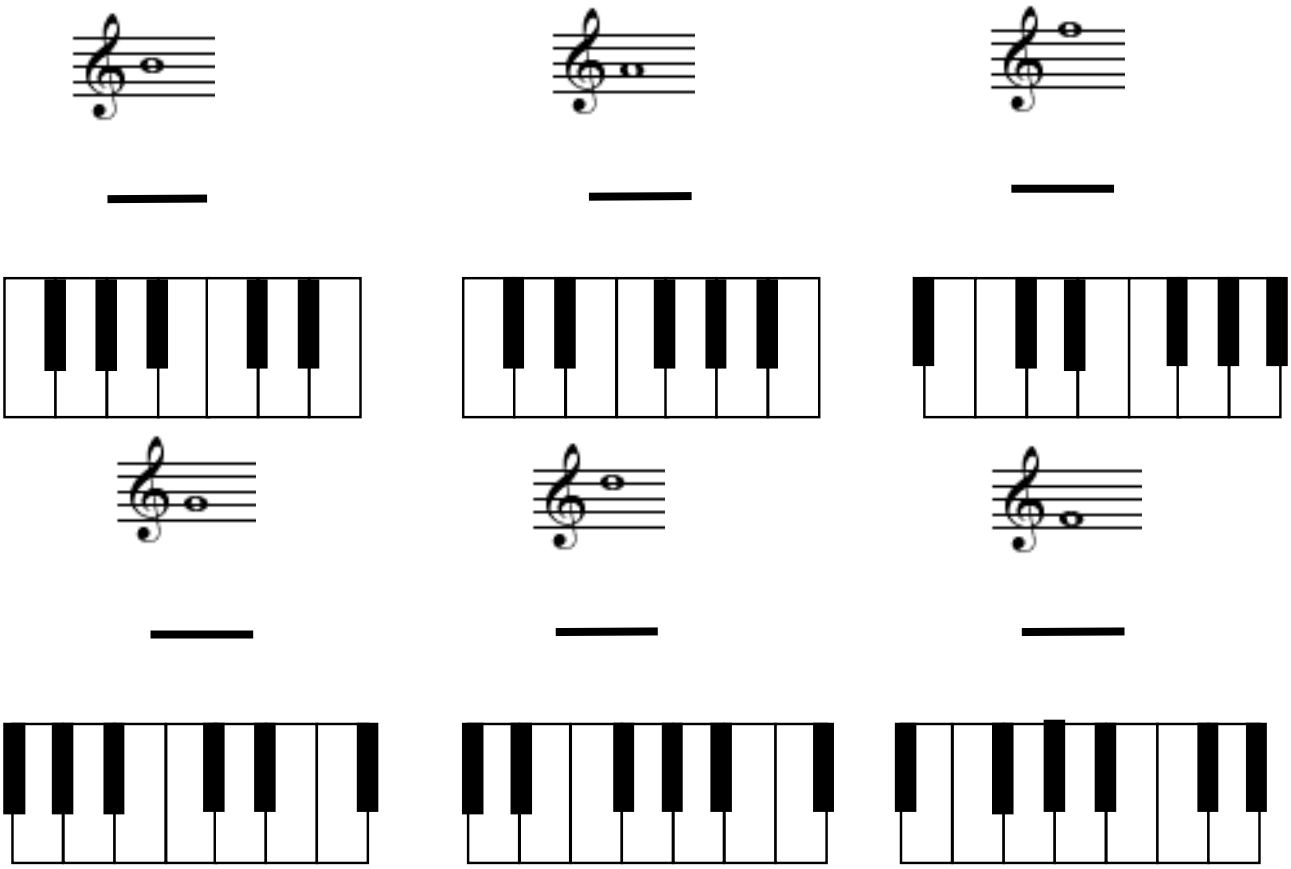

Write the letter names of the following notes using CAPITAL LETTERS, than place an asterisk (*) on the keyboard where the note would be located.

4

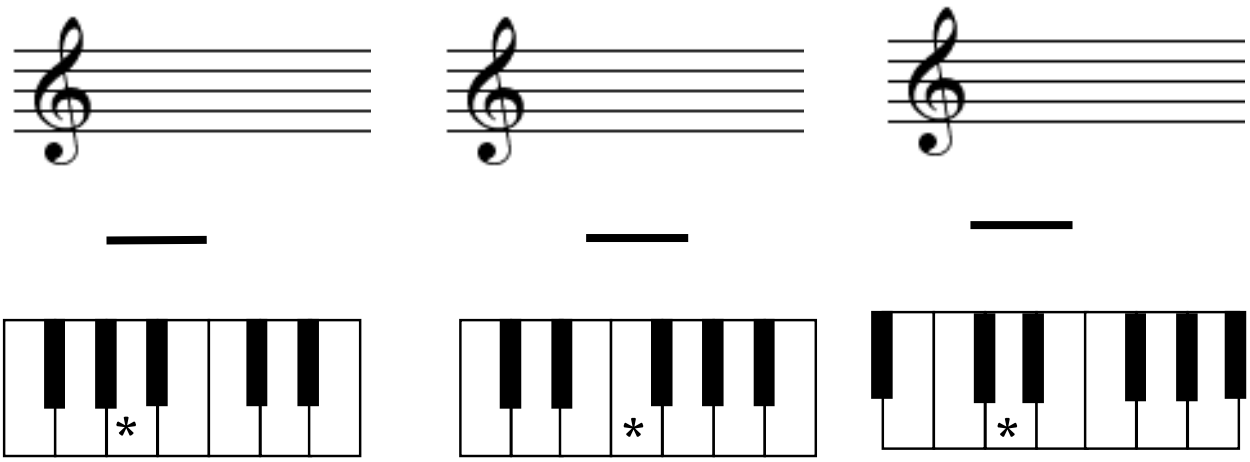

Write the notes on the staff indicated by the asterisk (*) on the keyboard. Write the letter names of the notes using CAPITAL LETTERS in the space provided.